Oxford Cambridge and RSA

A Level Mathematics B (MEI)

H640/01 Pure Mathematics and Mechanics
Question Paper

Wednesday 6 June 2018 – Morning

Time allowed: 2 hours

You must have:
- Printed Answer Booklet

You may use:
- a scientific or graphical calculator

INSTRUCTIONS
- Use black ink. HB pencil may be used for graphs and diagrams only.
- Complete the boxes provided on the Printed Answer Booklet with your name, centre number and candidate number.
- Answer **all** the questions.
- **Write your answer to each question in the space provided in the Printed Answer Booklet.** Additional paper may be used if necessary but you must clearly show your candidate number, centre number and question number(s).
- Do **not** write in the barcodes.
- You are permitted to use a scientific or graphical calculator in this paper.
- Final answers should be given to a degree of accuracy appropriate to the context.
- The acceleration due to gravity is denoted by $g\,\mathrm{m\,s^{-2}}$. Unless otherwise instructed, when a numerical value is needed, use $g = 9.8$.

INFORMATION
- The total number of marks for this paper is **100**.
- The marks for each question are shown in brackets **[ ]**.
- You are advised that an answer may receive **no marks** unless you show sufficient detail of the working to indicate that a correct method is used. You should communicate your method with correct reasoning.
- The Printed Answer Booklet consists of **20** pages. The Question Paper consists of **12** pages.

© OCR 2018 [603/1002/9]
DC (LK/SW) 164528/3
OCR is an exempt Charity

Find Personal Tutor from www.wisesprout.co.uk

Formulae A Level Mathematics B (MEI) (H640)

Arithmetic series

$S_n = \frac{1}{2}n(a+l) = \frac{1}{2}n\{2a+(n-1)d\}$

Geometric series

$S_n = \dfrac{a(1-r^n)}{1-r}$

$S_\infty = \dfrac{a}{1-r}$ for $|r| < 1$

Binomial series

$(a+b)^n = a^n + {}^n\mathrm{C}_1 a^{n-1}b + {}^n\mathrm{C}_2 a^{n-2}b^2 + \ldots + {}^n\mathrm{C}_r a^{n-r}b^r + \ldots + b^n \qquad (n \in \mathbb{N}),$

where ${}^n\mathrm{C}_r = {}_n\mathrm{C}_r = \dbinom{n}{r} = \dfrac{n!}{r!(n-r)!}$

$(1+x)^n = 1 + nx + \dfrac{n(n-1)}{2!}x^2 + \ldots + \dfrac{n(n-1)\ldots(n-r+1)}{r!}x^r + \ldots \qquad (|x| < 1,\ n \in \mathbb{R})$

Differentiation

$\mathrm{f}(x)$	$\mathrm{f}'(x)$
$\tan kx$	$k\sec^2 kx$
$\sec x$	$\sec x \tan x$
$\cot x$	$-\mathrm{cosec}^2 x$
$\mathrm{cosec}\, x$	$-\mathrm{cosec}\, x \cot x$

Quotient Rule $y = \dfrac{u}{v},\ \dfrac{\mathrm{d}y}{\mathrm{d}x} = \dfrac{v\dfrac{\mathrm{d}u}{\mathrm{d}x} - u\dfrac{\mathrm{d}v}{\mathrm{d}x}}{v^2}$

Differentiation from first principles

$\mathrm{f}'(x) = \lim\limits_{h \to 0} \dfrac{\mathrm{f}(x+h) - \mathrm{f}(x)}{h}$

Integration

$\displaystyle\int \frac{\mathrm{f}'(x)}{\mathrm{f}(x)}\,\mathrm{d}x = \ln|\mathrm{f}(x)| + c$

$\displaystyle\int \mathrm{f}'(x)(\mathrm{f}(x))^n\,\mathrm{d}x = \frac{1}{n+1}(\mathrm{f}(x))^{n+1} + c$

Integration by parts $\displaystyle\int u\frac{\mathrm{d}v}{\mathrm{d}x}\,\mathrm{d}x = uv - \int v\frac{\mathrm{d}u}{\mathrm{d}x}\,\mathrm{d}x$

© OCR 2018

Find Personal Tutor from www.wisesprout.co.uk

Small angle approximations

$\sin\theta \approx \theta$, $\cos\theta \approx 1 - \frac{1}{2}\theta^2$, $\tan\theta \approx \theta$ where θ is measured in radians

Trigonometric identities

$\sin(A \pm B) = \sin A \cos B \pm \cos A \sin B$

$\cos(A \pm B) = \cos A \cos B \mp \sin A \sin B$

$\tan(A \pm B) = \dfrac{\tan A \pm \tan B}{1 \mp \tan A \tan B} \qquad \left(A \pm B \neq (k + \frac{1}{2})\pi\right)$

Numerical methods

Trapezium rule: $\int_a^b y\,\mathrm{d}x \approx \frac{1}{2}h\{(y_0 + y_n) + 2(y_1 + y_2 + \ldots + y_{n-1})\}$, where $h = \dfrac{b-a}{n}$

The Newton-Raphson iteration for solving $\mathrm{f}(x) = 0$: $x_{n+1} = x_n - \dfrac{\mathrm{f}(x_n)}{\mathrm{f}'(x_n)}$

Probability

$\mathrm{P}(A \cup B) = \mathrm{P}(A) + \mathrm{P}(B) - \mathrm{P}(A \cap B)$

$\mathrm{P}(A \cap B) = \mathrm{P}(A)\mathrm{P}(B \mid A) = \mathrm{P}(B)\mathrm{P}(A \mid B)$ **or** $\mathrm{P}(A \mid B) = \dfrac{\mathrm{P}(A \cap B)}{\mathrm{P}(B)}$

Sample variance

$s^2 = \dfrac{1}{n-1}S_{xx}$ where $S_{xx} = \Sigma(x_i - \bar{x})^2 = \Sigma x_i^2 - \dfrac{(\Sigma x_i)^2}{n} = \Sigma x_i^2 - n\bar{x}^2$

Standard deviation, $s = \sqrt{\text{variance}}$

The binomial distribution

If $X \sim \mathrm{B}(n, p)$ then $\mathrm{P}(X = r) = {}^n\mathrm{C}_r p^r q^{n-r}$ where $q = 1 - p$

Mean of X is np

Hypothesis testing for the mean of a Normal distribution

If $X \sim \mathrm{N}(\mu, \sigma^2)$ then $\bar{X} \sim \mathrm{N}\left(\mu, \dfrac{\sigma^2}{n}\right)$ and $\dfrac{\bar{X} - \mu}{\sigma/\sqrt{n}} \sim \mathrm{N}(0, 1)$

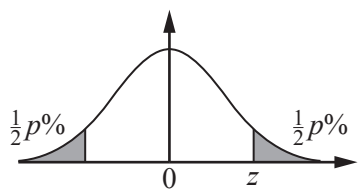

Percentage points of the Normal distribution

p	10	5	2	1
z	1.645	1.960	2.326	2.576

Kinematics

Motion in a straight line	Motion in two dimensions
$v = u + at$	$\mathbf{v} = \mathbf{u} + \mathbf{a}t$
$s = ut + \frac{1}{2}at^2$	$\mathbf{s} = \mathbf{u}t + \frac{1}{2}\mathbf{a}t^2$
$s = \frac{1}{2}(u + v)t$	$\mathbf{s} = \frac{1}{2}(\mathbf{u} + \mathbf{v})t$
$v^2 = u^2 + 2as$	
$s = vt - \frac{1}{2}at^2$	$\mathbf{s} = \mathbf{v}t - \frac{1}{2}\mathbf{a}t^2$

Find Personal Tutor from www.wisesprout.co.uk

Answer **all** the questions

Section A (23 marks)

1 Show that $(x-2)$ is a factor of $3x^3-8x^2+3x+2$. **[3]**

2 By considering a change of sign, show that the equation $e^x-5x^3=0$ has a root between 0 and 1. **[2]**

3 **In this question you must show detailed reasoning.**

Solve the equation $\sec^2\theta+2\tan\theta=4$ for $0° \leqslant \theta < 360°$. **[4]**

4 Rory pushes a box of mass 2.8 kg across a rough horizontal floor against a resistance of 19 N. Rory applies a constant horizontal force. The box accelerates from rest to $1.2\,\text{m}\,\text{s}^{-1}$ as it travels 1.8 m.

(i) Calculate the acceleration of the box. **[2]**

(ii) Find the magnitude of the force that Rory applies. **[2]**

5 The position vector **r** metres of a particle at time t seconds is given by

$$\mathbf{r}=(1+12t-2t^2)\mathbf{i}+(t^2-6t)\mathbf{j}.$$

(i) Find an expression for the velocity of the particle at time t. **[2]**

(ii) Determine whether the particle is ever stationary. **[2]**

6 Aleela and Baraka are saving to buy a car. Aleela saves £50 in the first month. She increases the amount she saves by £20 each month.

(i) Calculate how much she saves in two years. **[2]**

Baraka also saves £50 in the first month. The amount he saves each month is 12% more than the amount he saved in the previous month.

(ii) Explain why the amounts Baraka saves each month form a geometric sequence. **[1]**

(iii) Determine whether Baraka saves more in two years than Aleela. **[3]**

Find Personal Tutor from www.wisesprout.co.uk

Answer **all** the questions

Section B (77 marks)

7

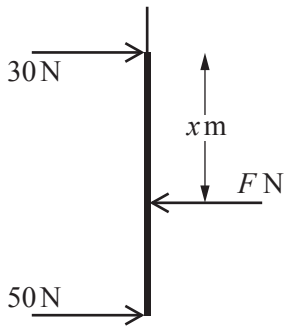

Fig. 7

A rod of length 2 m hangs vertically in equilibrium. Parallel horizontal forces of 30 N and 50 N are applied to the top and bottom and the rod is held in place by a horizontal force F N applied x m below the top of the rod as shown in Fig. 7.

(i) Find the value of F. **[1]**

(ii) Find the value of x. **[2]**

8 **(i)** Show that $8\sin^2 x\cos^2 x$ can be written as $1-\cos 4x$. **[3]**

(ii) Hence find $\int \sin^2 x\cos^2 x\,dx$. **[3]**

Find Personal Tutor from www.wisesprout.co.uk

9

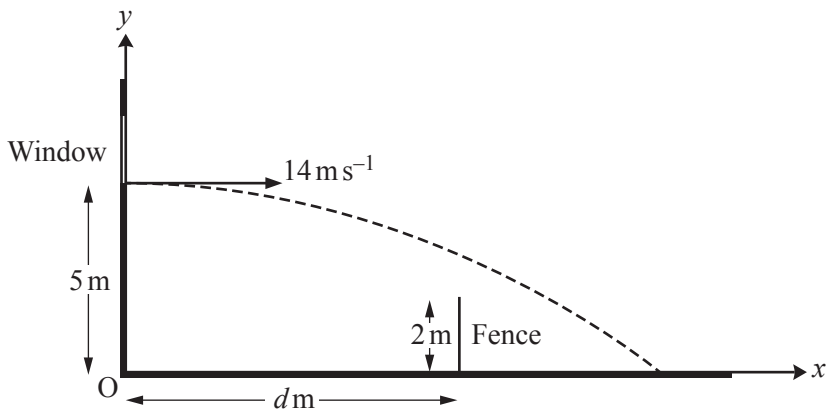

Fig. 9

A pebble is thrown horizontally at $14\,\text{m}\,\text{s}^{-1}$ from a window which is 5 m above horizontal ground. The pebble goes over a fence 2 m high d m away from the window as shown in Fig. 9. The origin is on the ground directly below the window with the x-axis horizontal in the direction in which the pebble is thrown and the y-axis vertically upwards.

(i) Find the time the pebble takes to reach the ground. **[3]**

(ii) Find the cartesian equation of the trajectory of the pebble. **[4]**

(iii) Find the range of possible values for d. **[3]**

10

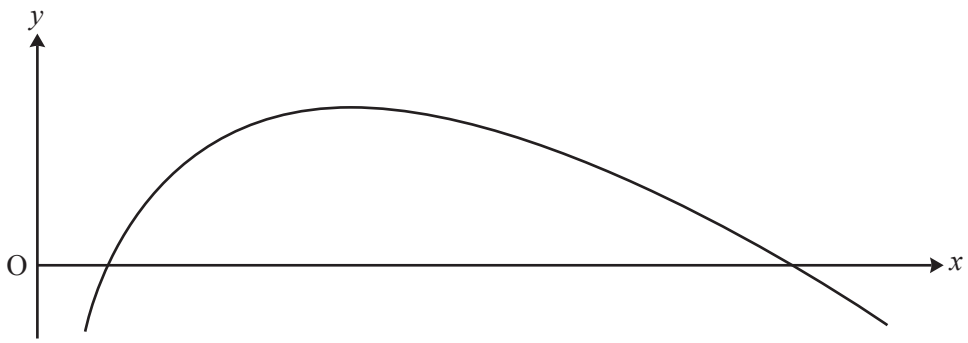

Fig. 10

Fig. 10 shows the graph of $y = (k - x)\ln x$ where k is a constant ($k > 1$).

Find, in terms of k, the area of the finite region between the curve and the x-axis. **[8]**

Find Personal Tutor from www.wisesprout.co.uk

11

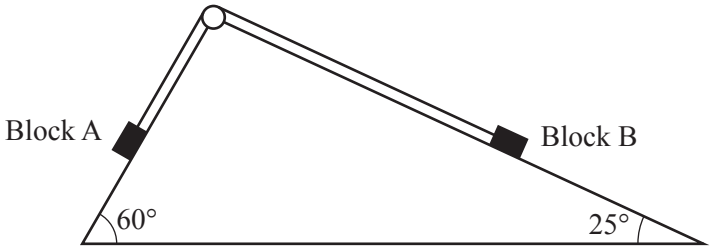

Fig. 11

Fig. 11 shows two blocks at rest, connected by a light inextensible string which passes over a smooth pulley. Block A of mass 4.7 kg rests on a smooth plane inclined at 60° to the horizontal. Block B of mass 4 kg rests on a rough plane inclined at 25° to the horizontal. On either side of the pulley, the string is parallel to a line of greatest slope of the plane. Block B is on the point of sliding up the plane.

(i) Show that the tension in the string is 39.9 N correct to 3 significant figures. **[2]**

(ii) Find the coefficient of friction between the rough plane and Block B. **[5]**

12

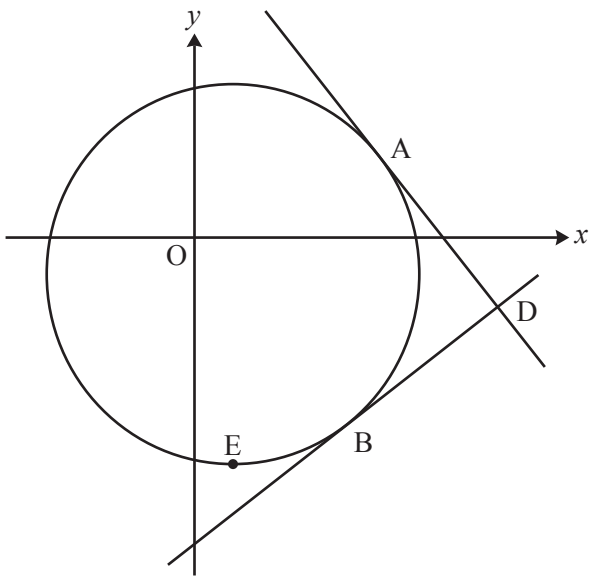

Fig. 12

Fig. 12 shows the circle $(x-1)^2+(y+1)^2=25$, the line $4y=3x-32$ and the tangent to the circle at the point A (5, 2). D is the point of intersection of the line $4y=3x-32$ and the tangent at A.

(i) Write down the coordinates of C, the centre of the circle. **[1]**

(ii) (*A*) Show that the line $4y=3x-32$ is a tangent to the circle. **[4]**

(*B*) Find the coordinates of B, the point where the line $4y=3x-32$ touches the circle. **[1]**

(iii) Prove that ADBC is a square. **[3]**

(iv) The point E is the lowest point on the circle. Find the area of the sector ECB. **[5]**

Find Personal Tutor from www.wisesprout.co.uk

13 The function $f(x)$ is defined by $f(x) = \sqrt[3]{27-8x^3}$. Jenny uses her scientific calculator to create a table of values for $f(x)$ and $f'(x)$.

x	$f(x)$	$f'(x)$
0	3	0
0.25	2.9954	–0.056
0.5	2.9625	–0.228
0.75	2.8694	–0.547
1	2.6684	–1.124
1.25	2.2490	–1.977
1.5	0	ERROR

(i) Use calculus to find an expression for $f'(x)$ and hence explain why the calculator gives an error for $f'(1.5)$. **[3]**

(ii) Find the first three terms of the binomial expansion of $f(x)$. **[3]**

(iii) Jenny integrates the first three terms of the binomial expansion of $f(x)$ to estimate the value of $\int_0^1 \sqrt[3]{27-8x^3}\,dx$. Explain why Jenny's method is valid in this case. (You do not need to evaluate Jenny's approximation.) **[2]**

(iv) Use the trapezium rule with 4 strips to obtain an estimate for $\int_0^1 \sqrt[3]{27-8x^3}\,dx$. **[3]**

The calculator gives 2.921 174 38 for $\int_0^1 \sqrt[3]{27-8x^3}\,dx$. The graph of $y = f(x)$ is shown in Fig. 13.

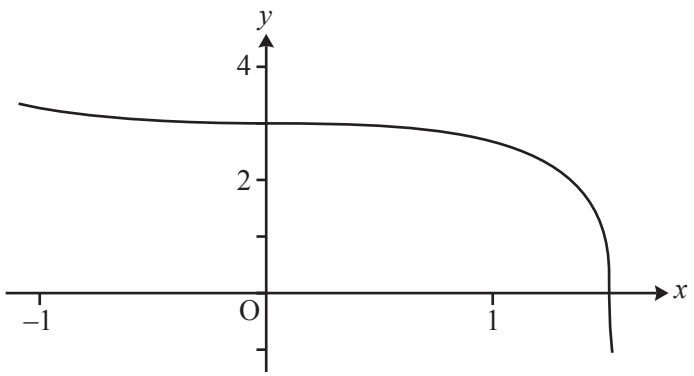

Fig. 13

(v) Explain why the trapezium rule gives an underestimate. **[1]**

Find Personal Tutor from www.wisesprout.co.uk

14 The velocity of a car, $v\,\mathrm{m\,s^{-1}}$ at time t seconds, is being modelled. Initially the car has velocity $5\,\mathrm{m\,s^{-1}}$ and it accelerates to $11.4\,\mathrm{m\,s^{-1}}$ in 4 seconds.

In model A, the acceleration is assumed to be uniform.

(i) Find an expression for the velocity of the car at time t using this model. **[3]**

(ii) Explain why this model is not appropriate in the long term. **[1]**

Model A is refined so that the velocity remains constant once the car reaches $17.8\,\mathrm{m\,s^{-1}}$.

(iii) Sketch a velocity-time graph for the motion of the car, making clear the time at which the acceleration changes. **[3]**

(iv) Calculate the displacement of the car in the first 20 seconds according to this refined model. **[3]**

In model B, the velocity of the car is given by

$$v = \begin{cases} 5 + 0.6t^2 - 0.05t^3 & \text{for } 0 \leqslant t \leqslant 8, \\ 17.8 & \text{for } 8 < t \leqslant 20. \end{cases}$$

(v) Show that this model gives an appropriate value for v when $t = 4$. **[1]**

(vi) Explain why the value of the acceleration immediately before the velocity becomes constant is likely to mean that model B is a better model than model A. **[3]**

(vii) Show that model B gives the same value as model A for the displacement at time 20 s. **[3]**

END OF QUESTION PAPER

Find Personal Tutor from www.wisesprout.co.uk

BLANK PAGE

Find Personal Tutor from www.wisesprout.co.uk

BLANK PAGE

Find Personal Tutor from www.wisesprout.co.uk

OCR
Oxford Cambridge and RSA

Copyright Information

OCR is committed to seeking permission to reproduce all third-party content that it uses in its assessment materials. OCR has attempted to identify and contact all copyright holders whose work is used in this paper. To avoid the issue of disclosure of answer-related information to candidates, all copyright acknowledgements are reproduced in the OCR Copyright Acknowledgements Booklet. This is produced for each series of examinations and is freely available to download from our public website (www.ocr.org.uk) after the live examination series.

If OCR has unwittingly failed to correctly acknowledge or clear any third-party content in this assessment material, OCR will be happy to correct its mistake at the earliest possible opportunity.

For queries or further information please contact the Copyright Team, First Floor, 9 Hills Road, Cambridge CB2 1GE.

OCR is part of the Cambridge Assessment Group; Cambridge Assessment is the brand name of University of Cambridge Local Examinations Syndicate (UCLES), which is itself a department of the University of Cambridge.

Find Personal Tutor from www.wisesprout.co.uk