

Please write clearly in block capitals.	
Centre number	Candidate number
Surname	
Forename(s)	
Candidate signature	

A-level BUSINESS

Paper 2 Business 2

Monday 3 June 2019

Afternoon

Time allowed: 2 hours

For this paper you must have:

• a calculator.

Instructions

- Use black ink or black ball-point pen.
- Fill in the boxes at the top of this page.
- Answer all questions.
- You must answer the questions in the spaces provided.
 Do not write outside the box around each page or on blank pages.
- Do all rough work in this answer book. Cross through any work you do not want to be marked.

Information

- The marks for questions are shown in brackets.
- The maximum mark for this paper is 100.

For Examiner's Use		
Question	Mark	
1.1		
1.2		
1.3		
1.4		
1.5		
2.1		
2.2		
2.3		
3.1		
3.2		
3.3		
TOTAL		





		Do not write	
	Answer all questions in the spaces provided.	outside the box	
Read the info	Read the information below and then answer the questions that follow.		
	Market research data on the UK Ready to Eat (RTE) breakfast cereals market		
Appendix A	Sales of the largest four manufacturers in the UK RTE breakfast cereal market in 2017		
Appendix A cann	ot be reproduced here due to third-party copyright restrictions.	Find Personal Tutor from www.wisesprout.co.uk	
Appendix B	Index of UK retail sales of RTE breakfast cereals, by value and volume, 2018–2023		
Appendix B cann	ot be reproduced here due to third-party copyright restrictions.	找名校导师,用小草线上辅导(微信小程序同名)	



0 1

box

Appendix C Percentage of survey respondents selecting product features they think are important when choosing an RTE breakfast cereal

Appendix C cannot be reproduced here due to third-party copyright restrictions.

Sample: 1762 internet users aged 16+ who typically eat RTE breakfast cereal

Appendix D Percentage of market research survey respondents agreeing or disagreeing with a statement relating to RTE breakfast cereals

Appendix D cannot be reproduced here due to third-party copyright restrictions.

Sample: 1762 internet users aged 16+ who typically eat RTE breakfast cereal

Appendix E Data on Kellogg's global sales and advertising spending

Appendix E cannot be reproduced here due to third-party copyright restrictions.

0 3

01.1	'The data in Appendix E shows that the fall in advertising spending by Kellogg's from 2013 to 2017 has caused lower sales.'	Do not write outside the box
	Explain why this statement might not be correct. [2 marks]	
		2
0 1.2	Appendix B shows the actual and forecasted data for the value and the volume of sales of RTE breakfast cereals between 2018 and 2023.	Find Personal Tutor from www.wisesprout.co.uk
	Explain how it is possible for the value of sales to increase when the volume of sales is falling. [2 marks]	or from www.
		wisesprout.co.
		2
0 1.3	Use Appendix A to calculate the combined market share of the largest four manufacturers of RTE cereals. [3 marks]	式名校导师,用小草线⊥ □ □ □ □ □ □ □ □ □ □ □ □ □ □ □ □ □ □ □
		用小草线上辅导(微信小程序同名
		四 第 同名))
		3



Analyse how the combined market share of the largest four manufacturers in the UK RTE breakfast cereal market might affect the threat of entry by other businesses into this market.
[9 marks]
Extra space



Do not write outside the box Find Personal Tutor from www.wisesprout.co.uk 找名校导师,用小草线上辅导(微信小程序同名) 9



0 1.5	Kellogg's is developing a new RTE breakfast cereal for the UK and has examined the market research data in Appendices A to E .	Do not write outside the box
	Do you think that the use of this market research will guarantee that this new product achieves high sales? Justify your answer.	
	[16 marks]	
		Find P
		Find Personal Tutor from www.wisesprout.co.uk
		utor from v
		www.wises
		sprout.co.u
		找名校导师,用小草线上辅导(微信小程序同名)
		用小草线」
		二辅导(微
		同名辞小司
		名)



Extra space		
·	 	



10



0 2

Read the information below and then answer the guestions that follow.

WeRide plc

WeRide (WR) is a taxi business. It has an app that allows its passengers to find and book the nearest driver themselves. WR has grown quickly and its service is now available in over 400 cities in 60 countries. It employs its taxi drivers on flexible employment contracts.

Stricter laws are threatening WR's growth in the taxi market in some locations. For example, several cities have:

- imposed limits on the number of new licences for all taxis in order to reduce congestion and pollution
- banned WR because of concerns that its vehicles do not meet new safety regulations.

In 2018, WR announced a change to its future strategy. Instead of trying to grow its taxi business further, WR intends to invest several million pounds in developing a rental service for electric bicycles. This will be delivered through its app.

WR's Chief Executive said that individual methods of transport, such as electric bicycles, were better suited to travelling around cities than cars these days. She recognises that the move into the rental of electric bicycles might damage short-term profits, but thinks it is the right long-term strategy for the business.

Although the profit margin on an electric bicycle ride will be less than a taxi ride, WR's Chief Executive believes that the profits from electric bicycles will eventually be higher than from taxis. However, some investors are concerned about the impact on dividends of the decision to move into electric bicycles.





0 2 . 1	WR has made a strategic decision to move into electric bicycle rentals.	Do not write outside the box
	Analyse the possible impact of this on the market capitalisation of the company. [9 marks]	
	Extra space	



Do not write outside the box Find Personal Tutor from www.wisesprout.co.uk 找名校导师,用小草线上辅导(微信小程序同名) 9



			Do not write
02.2	WR employs its taxi drivers on flexible employment contracts.		outside the box
	Analyse one advantage and one disadvantage of this for the business.	[9 marks]	
			Finc
			Find Personal Tutor from www.wisesprout.co.uk
			nal Tut
			tor fror
			n www
			.wisesp
			prout.c
			o.uk
			找
			校早
			找名校导师,用小草线上辅导(微信小程序同名)
			草线上
			前 (1 (1 (1 (1) (1) (1) (1) (1) (
			费 信 小利
			₽ 序 回 谷
	Extra space		Ŭ



ot write ide the iox

9	
•	

 1	4	

	Do no outsid
	bo
	9
	l

2.3	Stricter laws have affected WR's taxi business.	Do no outsi b
	To what extent do you think that legal changes create more threats than opportunities for businesses?	
	[16 marks]	





Extra space		
-		



1	6
	•



0 3

Read the information below and then answer the questions that follow.

Galin plc

Galin is a large multinational company that sells products in 10 different categories, including fabric care (eg washing powder), home care (eg furniture polish) and hair care (eg shampoo) products. It has 50 different brands and in 2018 achieved global sales of \$60 billion.

Galin has chosen to have a regional organisational structure, dividing the world into six regions: North America, Europe, Asia, Latin America, the Middle East and Africa. There are major differences between these regions: for example, in terms of market conditions, labour markets and economic factors.

In 2018 Galin invested 3% of its sales revenue into research and development (compared with an industry average of 1%) and owned 55 000 patents. Its new products achieve high profit margins. When developing products, Galin encourages collaboration between people in different jobs.

An objective of the company for 2019 is to increase labour productivity.



Do not write outside the



		Do not write outside the
0 3.1	Galin:	box
	invests in research and development	
	owns a number of patents.	
	Analyse how these two factors help Galin to achieve high profit margins on its new	
	Analyse how these two factors help Galin to achieve high profit margins on its new products.	
	[9 marks]	
		_
		-Ind
		Find Personal Futor from www.wisesprout.co.uk
		sona
		Itor
		Tror
		n S
		WW./
		MISE
		sprc
		out.c
		0.UK
		5
		找 白 牧 平 判 ,
		석
		田小三
		早线上辅导(
		日 載
		4(
		(교)
		EV. [7]
		司头后
		1
	Extra space	



2 0

20

03.2	Analyse why Galin has chosen a regional organisational structure rather than a functional one.	Do not write outside the box
	[9 marks]	
		T
		Find Personal Tutor from www.wisesprout.co.uk
		sonal
		luto
		r trom
		V.WISE
		isprou
		ut.co.u
		LX LX
		X
		и Х Ш
		古 小日
		找 名校导师,用小早线上 缃导(微 信小程序间名)
		も
		流1言 4
		「推送」
	Extra space	回 治 (







) 3.3	Galin wants to increase labour productivity.	Do not outside box
	To what extent do you think that attempts by businesses to increase labour productivity will be welcomed by employees? [16 marks]	




Extra space		




END OF QUESTIONS	

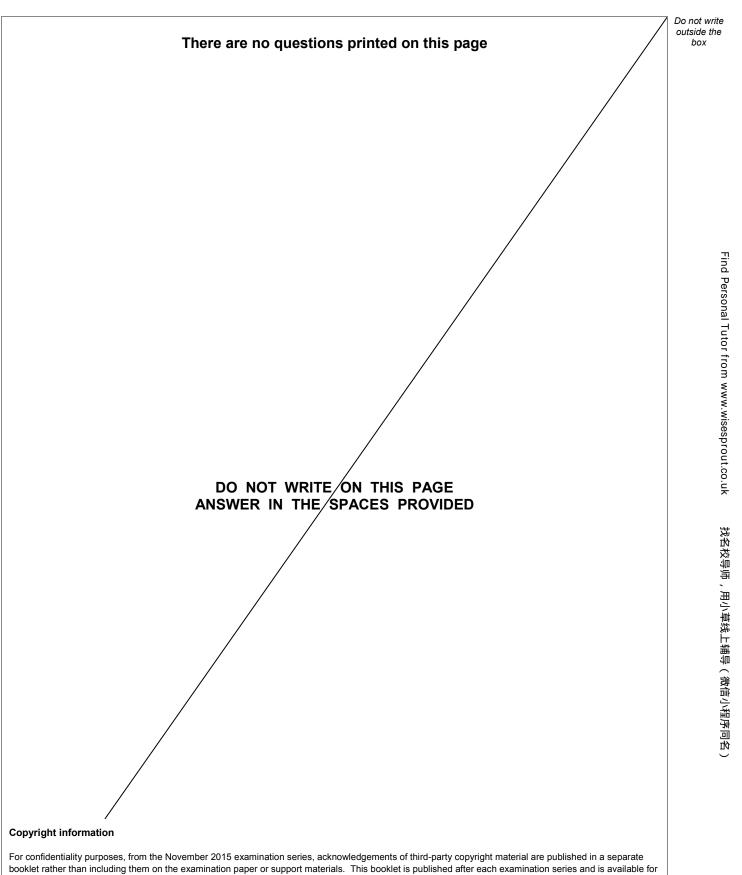












Permission to reproduce all copyright material has been applied for. In some cases, efforts to contact copyright-holders may have been unsuccessful and AQA will be happy to rectify any omissions of acknowledgements. If you have any queries please contact the Copyright Team, AQA, Stag Hill House, Guildford, GU2 7XJ.

Copyright © 2019 AQA and its licensors. All rights reserved.

free download from www.aqa.org.uk after the live examination series.





IB/G/Jun19/7132/2