Please write clearly in block capitals.

Centre number | | | | | | Candidate number | | | | |

Surname _____

Forename(s) _____

Candidate signature _____

A-level
BUSINESS

Paper 2 Business 2

Monday 11 June 2018 Afternoon Time allowed: 2 hours

Materials

For this paper you must have:
- a calculator.

Instructions
- Use black ink or black ball-point pen.
- Fill in the boxes at the top of this page.
- Answer **all** questions.
- You must answer the questions in the spaces provided. Do not write outside the box around each page or on blank pages.
- Do all rough work in this answer book. Cross through any work you do not want to be marked.

Information
- The marks for questions are shown in brackets.
- The maximum mark for this paper is 100.

For Examiner's Use	
Question	Mark
1.1	
1.2	
1.3	
1.4	
1.5	
2.1	
2.2	
2.3	
3.1	
3.2	
3.3	
TOTAL	

Find Personal Tutor from www.wisesprout.co.uk

Answer **all** questions in the spaces provided.

Do not write outside the box

0 1 Marks and Spencer plc is one of the UK's leading retailers. It provides its own-brand food, clothing and home products in 1433 stores worldwide and online.

Appendix A Extracts from Marks and Spencer plc's published financial accounts

Balance sheet as at 1 April 2017

	£ million
Assets	
Non-current assets	6 569
Current assets	1 723
Liabilities	
Current liabilities	2 368
Non-current liabilities	2 774
Net assets	3 150
Equity	
Total equity	3 150

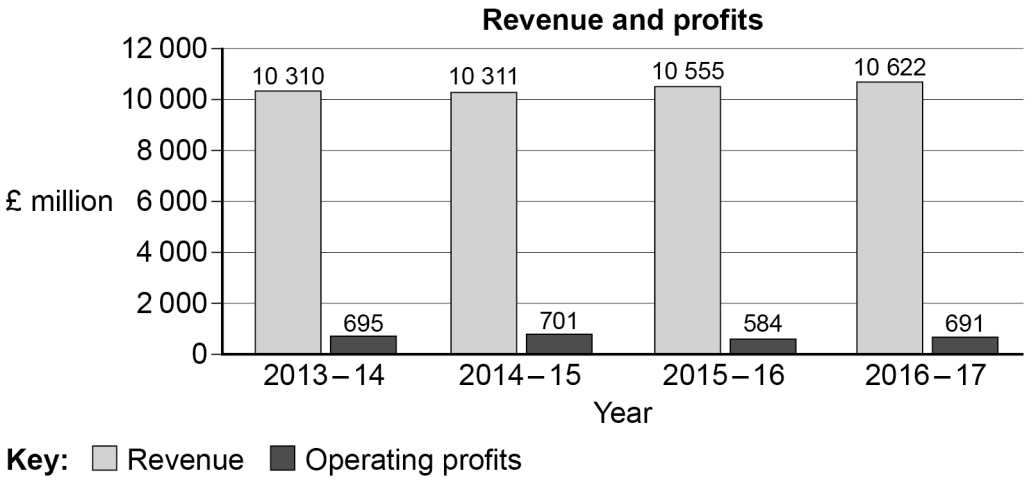

Appendix B Marks and Spencer plc's revenue and operating profit 2013–14 to 2016–17

Find Personal Tutor from www.wisesprout.co.uk

Do not write outside the box

Appendix C Marks and Spencer plc customer data for financial year ending 1 April 2017

	Total number of customers	Percentage change on previous year	Average number of times a year a customer buys from Marks & Spencer	Percentage change on previous year
Food	20.5 million	+2.0%	22.5	0%
Clothing and home	24.6 million	0%	7.2	–5.3%

Appendix D Marks and Spencer plc online data

	2016–17	Percentage change on previous year
Total online revenue	£836.3 million	+5.6%
Weekly site visits	8.3 million	+11%

Appendix E Information on Marks and Spencer plc's Board of Directors in 2017

International experience: directors come from the following countries

China	Germany	Hong Kong	India	Japan	Italy
UK	Spain	Netherlands	Poland	South Africa	USA

Gender diversity: 70% of directors are male, 30% female

Industry sector experience of directors: retail 90%, consumer 100%, finance 60%, e-commerce and technology 40%

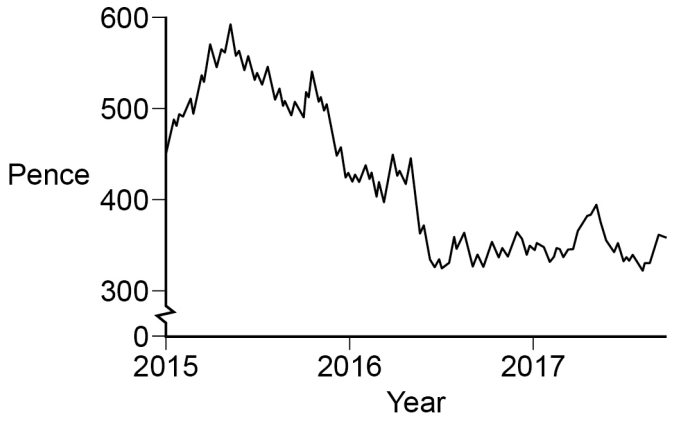

Appendix F Marks and Spencer plc's share price

Find Personal Tutor from www.wisesprout.co.uk

Do not write outside the box

0 1 . 1 Explain, with an example, what is meant by non-current assets.

[2 marks]

2

0 1 . 2 Explain **one** possible reason why the share price of Marks and Spencer plc fell between mid-2015 and the end of 2017.

[3 marks]

3

Find Personal Tutor from www.wisesprout.co.uk

Do not write outside the box

0 1 . 3 Calculate the following ratios for Marks and Spencer plc for the financial year ending 1 April 2017 to two decimal places.

[9 marks]

The return on capital employed _____

Workings _____

_____

_____

_____

_____

The gearing ratio _____

Workings _____

_____

_____

_____

_____

The current ratio _____

Workings _____

_____

_____

_____

_____

9

Question 1 continues on the next page

Find Personal Tutor from www.wisesprout.co.uk

Do not write outside the box

0 1 . 4 Using **Appendix E**, explain **two** potential benefits to Marks and Spencer plc of the diversity of its Board of Directors.

[6 marks]

Extra space

6

Find Personal Tutor from www.wisesprout.co.uk

Do not write outside the box

0 1 . 5 In April 2017 a rival business was considering taking over Marks and Spencer plc. How useful do you think the data provided in **Appendices A** to **F** might have been to this rival business when deciding whether to make a take-over bid? Justify your answer.

[16 marks]

Find Personal Tutor from www.wisesprout.co.uk

Do not write outside the box

Extra space

Find Personal Tutor from www.wisesprout.co.uk

Do not write outside the box

Find Personal Tutor from www.wisesprout.co.uk

16

Turn over ►

Do not write outside the box

0 2 Read the information below and then answer the questions that follow.

Lego

The Lego Group is one of the largest manufacturers and retailers of play material in the world. It is a private limited company based in Denmark that is wholly owned by the Kristiansen family. The company's product range includes Lego, Lego Duplo, Lego Star Wars and Lego Friends.

Lego has been investing heavily in recent years; this has reduced the funds available for dividends. It is building new facilities in China and Mexico as part of its strategy to locate production nearer its markets. The company also invests significantly in attempts to spot consumer trends through market research and in new product development. Each year, new product launches account for approximately 60% of the company's sales.

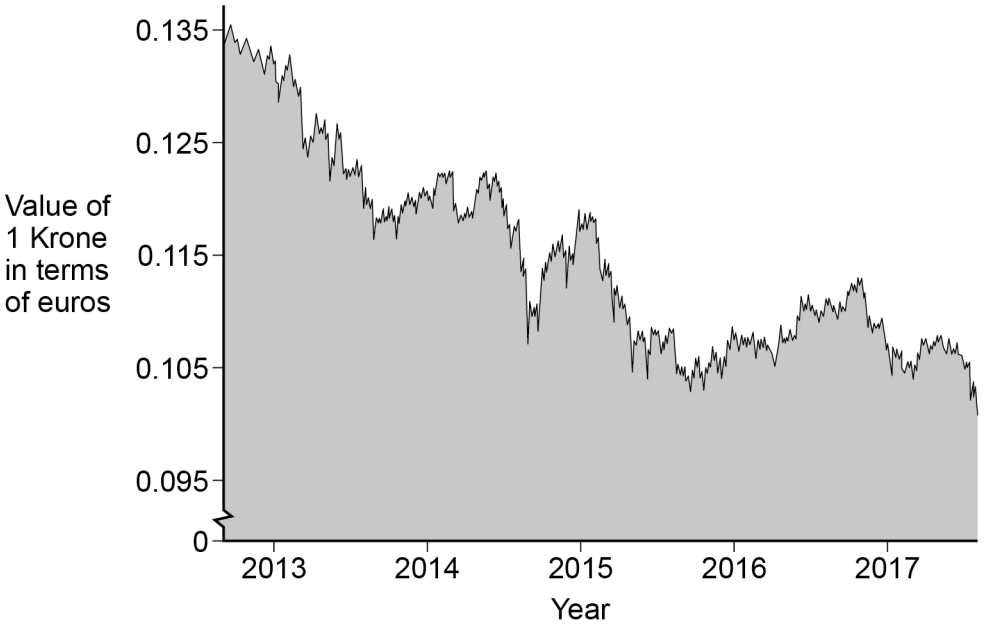

The company's profits are calculated in the Danish currency, the Krone. Given that it is a global business selling in over 130 countries and buying resources from around the world, the company's profits depend partly on exchange rates. A significant proportion of its sales are in Europe.

The company's mission statement is to 'Inspire and develop the builders of tomorrow'. Its culture is based on openness, trust and its core values of 'Creativity, Imagination, Fun, Learning, Quality and Care'. Lego's managers say that its continued success is made possible by the culture of the business and that it is important to take actions to help ensure employees share this culture.

Find Personal Tutor from www.wisesprout.co.uk

Do not write outside the box

0 2 . 1 Lego is a private limited company. Analyse how the decisions its managers make might be different if it was a public limited company.

[9 marks]

Extra space

Find Personal Tutor from www.wisesprout.co.uk

Do not write outside the box

Find Personal Tutor from www.wisesprout.co.uk

9

Do not write outside the box

0 2 . 2 Analyse the actions managers at Lego might take to help ensure that its employees share the culture of the business.

[9 marks]

Extra space

Find Personal Tutor from www.wisesprout.co.uk

Do not write outside the box

Find Personal Tutor from www.wisesprout.co.uk

9

Do not write outside the box

0 2 . 3 Lego's profits depend partly on exchange rate changes. To what extent do you think managers of **all** businesses need to worry about the impact of exchange rates on profits?

[16 marks]

Find Personal Tutor from www.wisesprout.co.uk

Do not write outside the box

Extra space

Find Personal Tutor from www.wisesprout.co.uk

Do not write outside the box

Find Personal Tutor from www.wisesprout.co.uk

16

Turn over ►

Do not write outside the box

0 3 Read the information below and then answer the questions that follow.

Global Airways (GA)

Cabin crew are staff on an airplane who look after the passengers. The managers of Global Airways (GA) have recently proposed new pay levels for cabin crew who join the company from January 2019. Their pay would be lower than the cabin crew already employed by the company. This is part of an effort by GA to cut costs to enable the business to be more price competitive in response to aggressive price cuts by rivals. GA managers believe that cutting the price of its tickets can help to increase the airline's operating profit margins on its flights.

A trade union, called UAS, represents many of the cabin crew staff. UAS has complained about the proposed pay levels. There has been one meeting so far between the UAS and senior management about the proposal. Managers want the pay deal to go ahead, UAS does not.

Since the meeting:
- UAS is considering whether to advise GA's cabin crew that they take strike action
- the managers of GA have arranged to lease planes and use crew from another airline if needed. Managers believe that with these contingency plans GA could operate over 99% of its normal flight schedule
- the managers have undertaken new research (Appendix G).

Appendix G New research for GA's management

- Income elasticity of demand for GA flights: +1.5
- Estimated annual income changes of GA's target market 2018–2020: –2%
- Cabin crew membership of UAS union has increased this year to 65%

Find Personal Tutor from www.wisesprout.co.uk

Do not write outside the box

0 3 . 1 GA is considering cutting the price of its tickets. Explain how this might increase its operating profit margin on each ticket sold.

[5 marks]

Extra space

5

Question 3 continues on the next page

Find Personal Tutor from www.wisesprout.co.uk

Do not write outside the box

0 3 . 2 Lewin's force field analysis identifies driving and restraining forces. Analyse one driving force **and** one restraining force in **Appendix G** for the proposed change to the pay levels for cabin crew.

[9 marks]

Extra space

Find Personal Tutor from www.wisesprout.co.uk

Do not write outside the box

Find Personal Tutor from www.wisesprout.co.uk

9

Turn over ►

Do not write outside the box

0 3 . 3 To what extent do you think it is essential for an airline to undertake contingency planning?

[16 marks]

Find Personal Tutor from www.wisesprout.co.uk

Do not write outside the box

Extra space

Find Personal Tutor from www.wisesprout.co.uk

Do not write outside the box

Find Personal Tutor from www.wisesprout.co.uk

16

END OF QUESTIONS

Copyright information

For confidentiality purposes, from the November 2015 examination series, acknowledgements of third party copyright material will be published in a separate booklet rather than including them on the examination paper or support materials. This booklet is published after each examination series and is available for free download from www.aqa.org.uk after the live examination series.

Permission to reproduce all copyright material has been applied for. In some cases, efforts to contact copyright-holders may have been unsuccessful and AQA will be happy to rectify any omissions of acknowledgements. If you have any queries please contact the Copyright Team, AQA, Stag Hill House, Guildford, GU2 7XJ.

Copyright © 2018 AQA and its licensors. All rights reserved.